Symmetry

Is the dotted line on each shape a line of symmetry or not?

1)

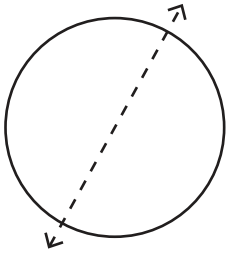

- ☐ It is a line of symmetry.
- ☐ It is not a line of symmetry.

2)

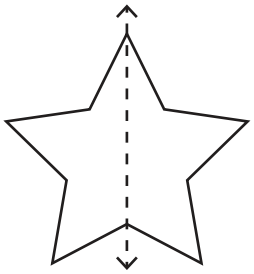

- ☐ It is a line of symmetry.
- ☐ It is not a line of symmetry.

3)

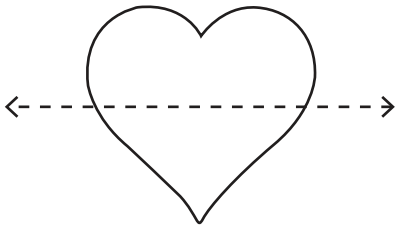

- ☐ It is a line of symmetry.
- ☐ It is not a line of symmetry.

4)

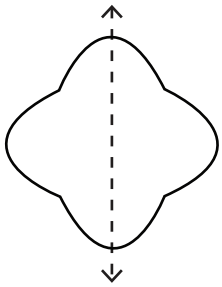

- ☐ It is a line of symmetry.
- ☐ It is not a line of symmetry.

5)

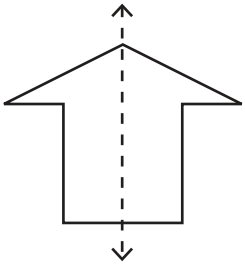

- ☐ It is a line of symmetry.
- ☐ It is not a line of symmetry.

6)

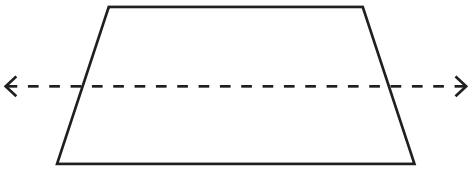

- ☐ It is a line of symmetry.
- ☐ It is not a line of symmetry.

7)

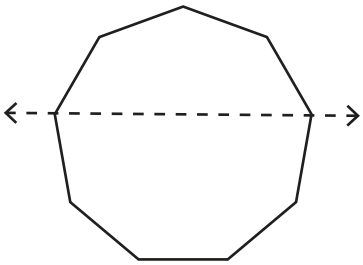

- ☐ It is a line of symmetry.
- ☐ It is not a line of symmetry.

8)

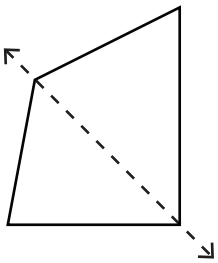

- ☐ It is a line of symmetry.
- ☐ It is not a line of symmetry.