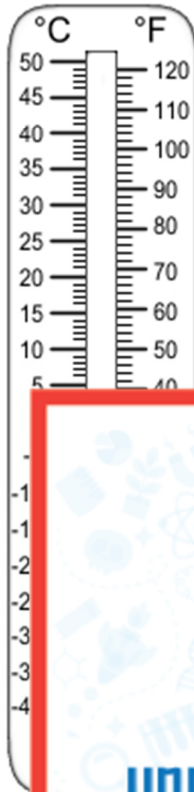



## Shading Thermometers

Shade each thermometer to indicate the specified temperature.


1)  $-32^{\circ}\text{C}$



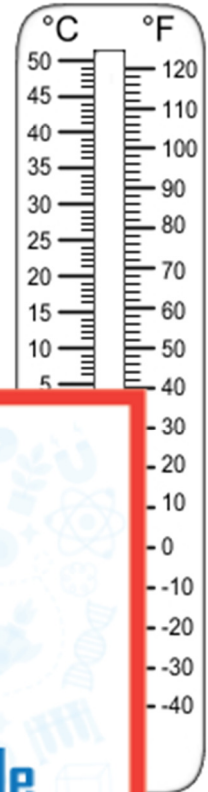
2)  $110^{\circ}\text{F}$




3)  $-20^{\circ}\text{C}$



4)  $72^{\circ}\text{F}$



5)



# Preview

Become a member to unlock  
unrestricted access to both printable  
and online worksheets.

[www.tutoringhour.com](http://www.tutoringhour.com)