Telling Time | A.M. and P.M.

A) Check the activity best suited for each time.

1)

11:00 A.M.

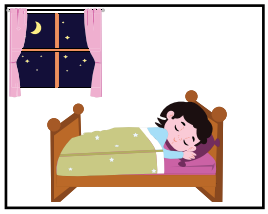

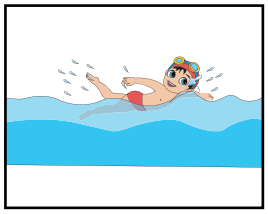

2)

1:00 P.M.

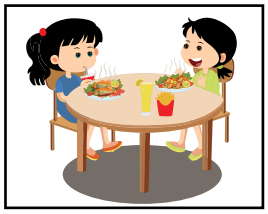

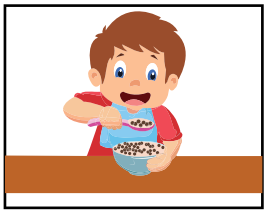

er

Preview

Become a member to unlock unrestricted access to both printable and online worksheets.

www.tutoringhour.com

B) S

hool

enjoying a sleepover party with friends

C) Read each scenario and match it to A.M. or P.M.

Saul went to the mall in the late evening hours.	A.M.	Phil sets the table for dinner.
Fiona is eating breakfast.	P.M.	Eric went to bed after midnight.