Telling Time

Answer Key

Read each clock and write the time.

1) 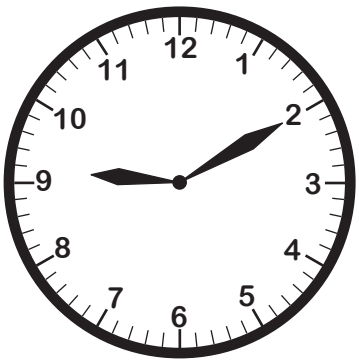

9:10

2) 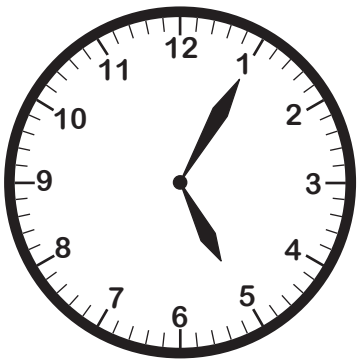

5:05

3) 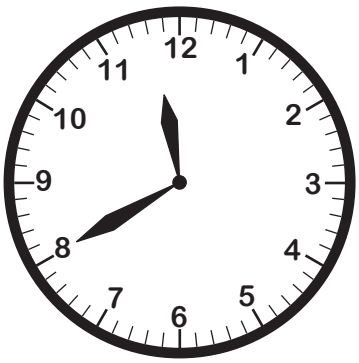

11:40

4) 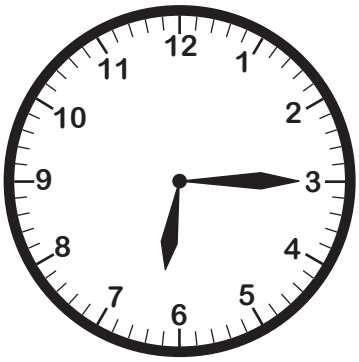

6:15

5) 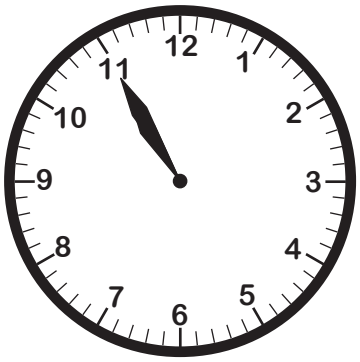

10:55

6) 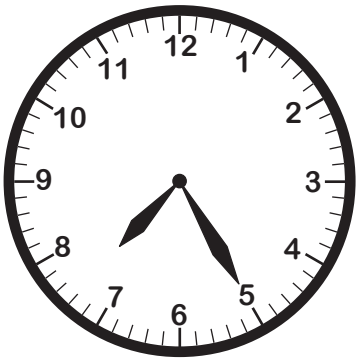

7:25

7) 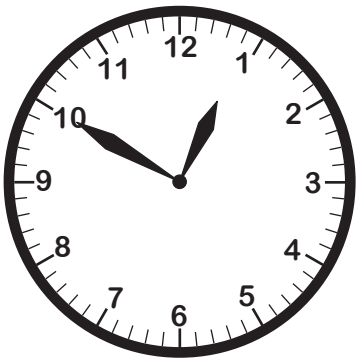

12:50

8) 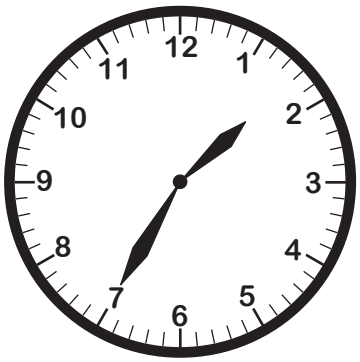

1:35

9) 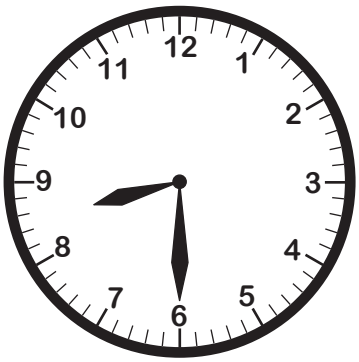

8:30