Transformation

Identify the transformation of each shape as a translation, reflection, or rotation.

1)

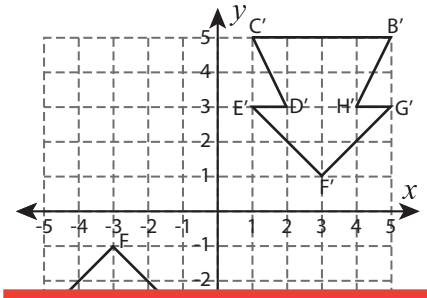

2)

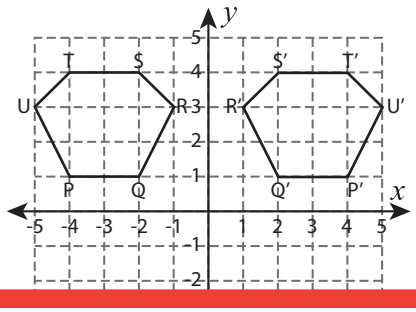

3)

Preview

Become a member to unlock unrestricted access to both printable and online worksheets.

www.tutoringhour.com

5)

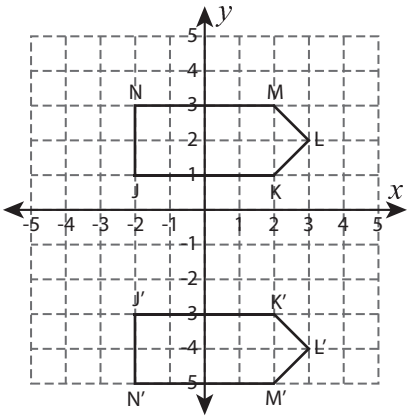

6)

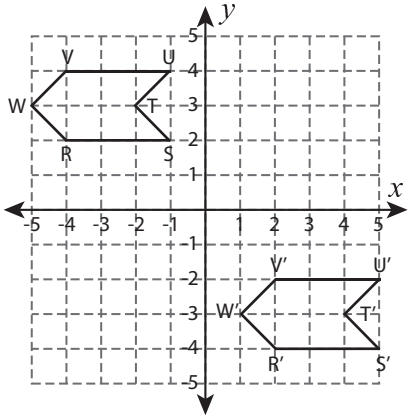