Translation

Answer Key

Translate and graph the image of each shape following the given instructions.

1)

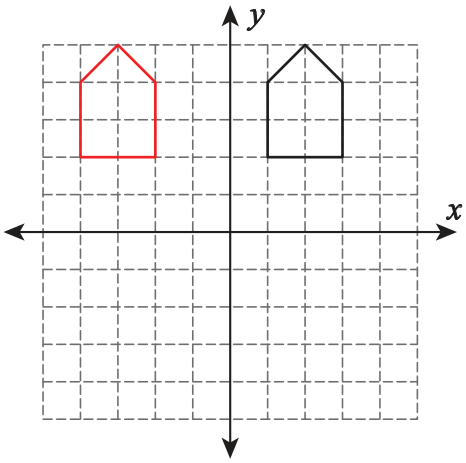

5 units left

2)

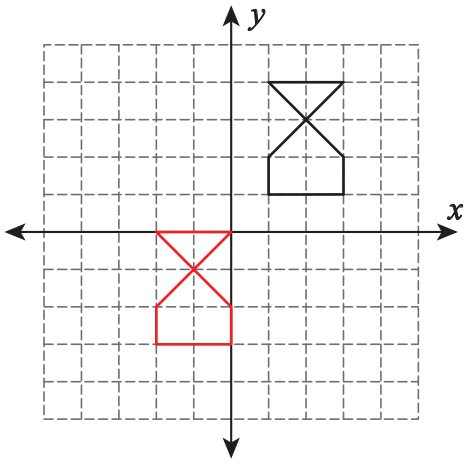

3 units left and 4 units down

3)

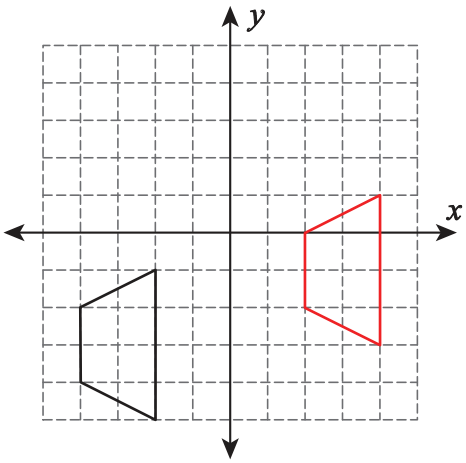

2 units up and 6 units right

4)

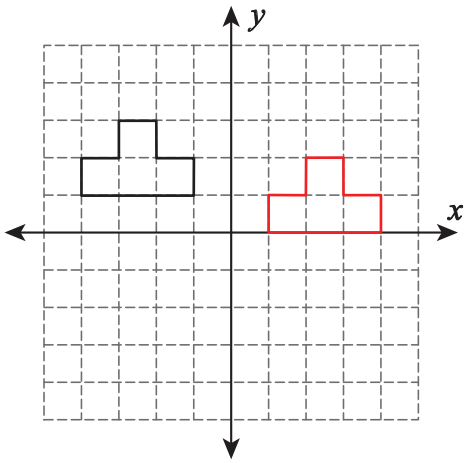

1 unit down and 5 units right

5)

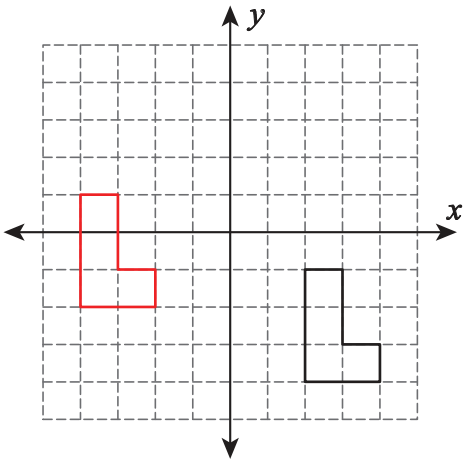

6 units left and 2 units up

6)

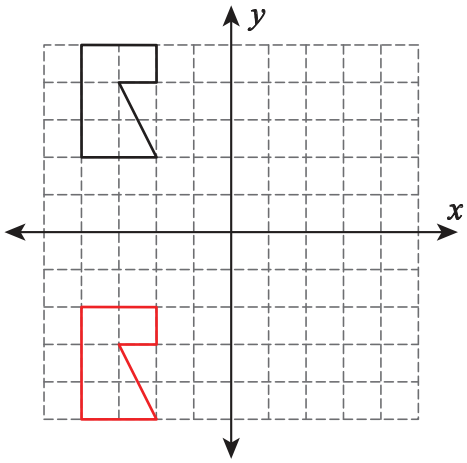

7 units down