Translation

Translate and graph the image of each shape following the given instructions.

1)

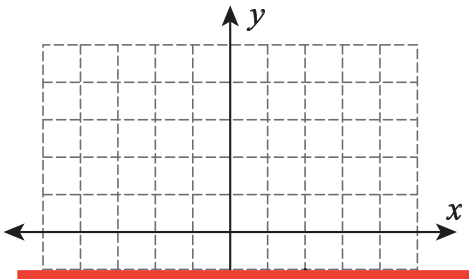

2 units up and 5 units left

2)

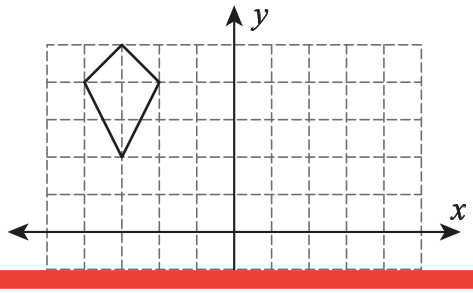

6 units right

3) 4

Preview

Become a member to unlock unrestricted access to both printable and online worksheets.

www.tutoringhour.com

5)

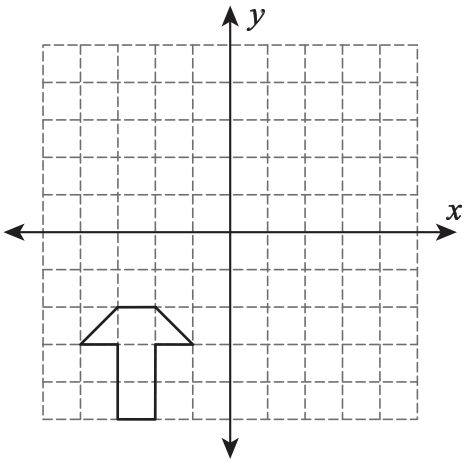

7 units up

6)

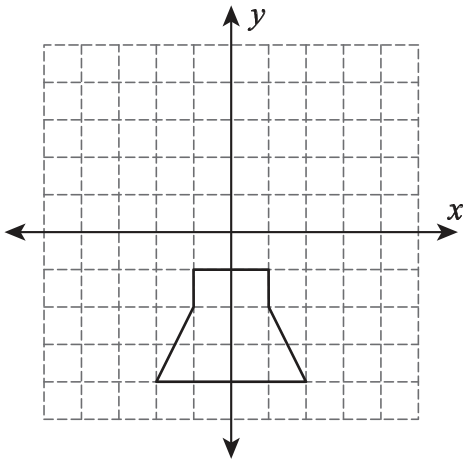

2 units right and 4 units up