Translation

Translate and graph the image of each shape following the given instructions.

1)

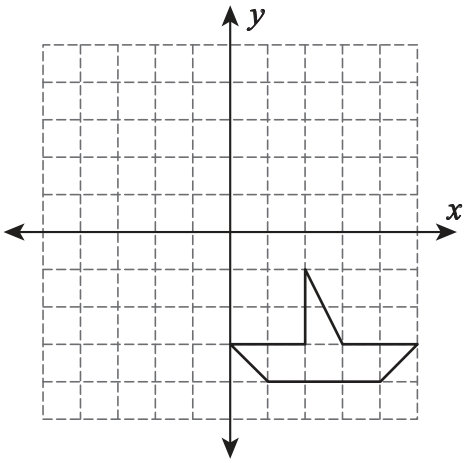

2 units up and 5 units left

2)

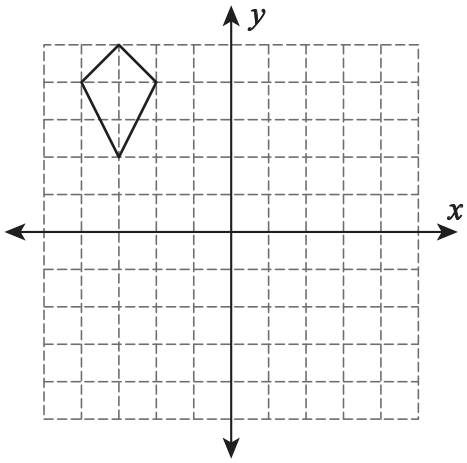

6 units right

3)

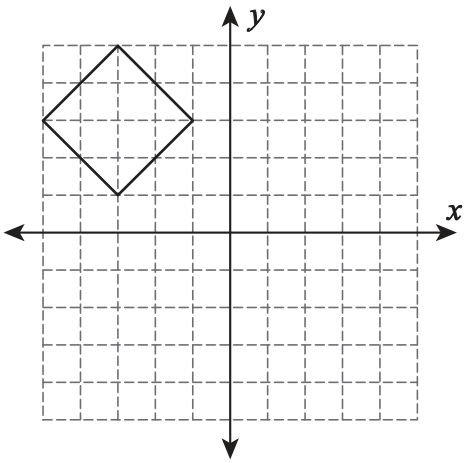

4 units down and 6 units right

4)

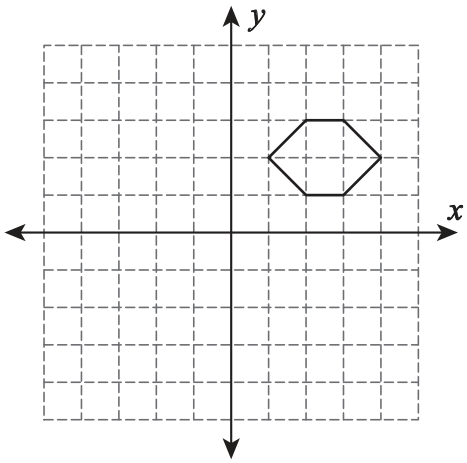

3 units down and 2 units left

5)

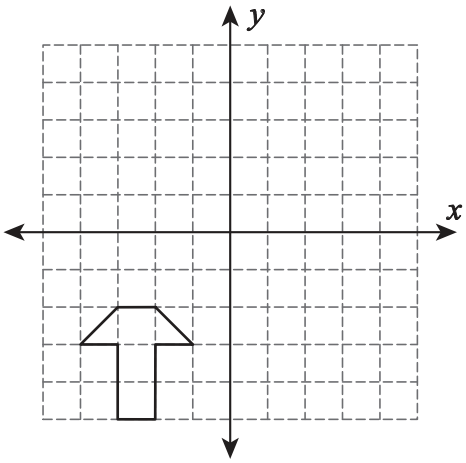

7 units up

6)

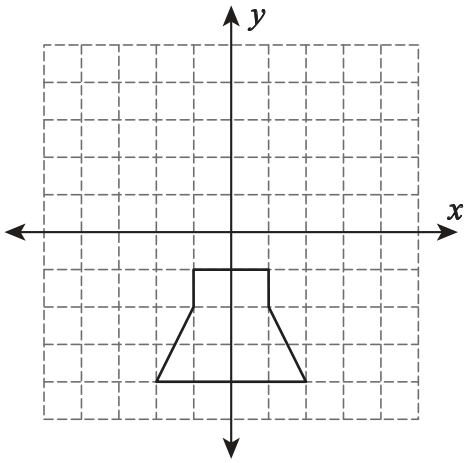

2 units right and 4 units up