# Volume of Composite Shapes

Find the volume of the shaded region in each solid shape. Round your answer to two decimal places. (Use 3.14 for π.)

1)

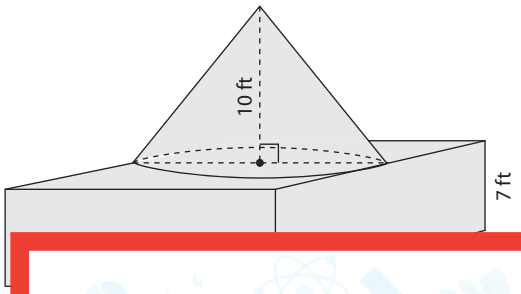


2)

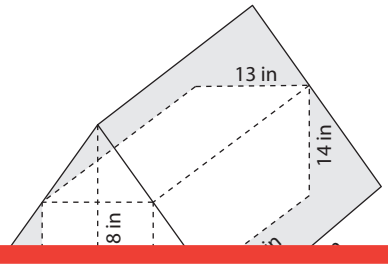


Preview

Become a member to unlock unrestricted access to both printable and online worksheets.

www.tutoringhour.com

3)

5)

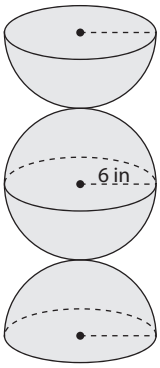


6)

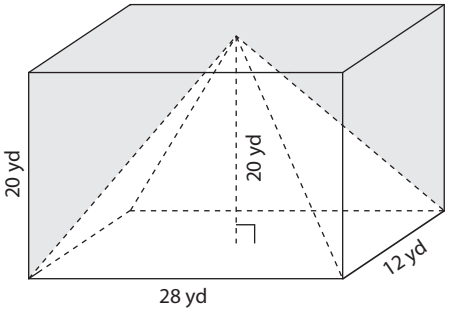