Volume | Counting Unit Cubes

Answer Key

Count the unit cubes and find the volume of each rectangular prism.

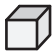 = 1 yd^3

1)

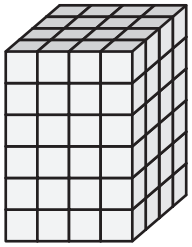

Volume = **96 yd^3**

2)

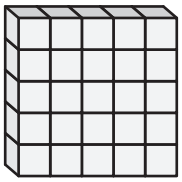

Volume = **25 yd^3**

3)

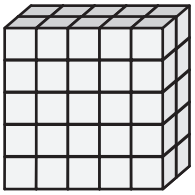

Volume = **50 yd^3**

4)

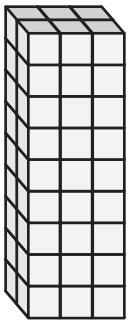

Volume = **54 yd^3**

5)

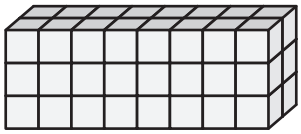

Volume = **48 yd^3**

6)

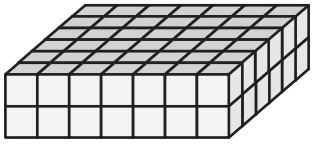

Volume = **84 yd^3**

7)

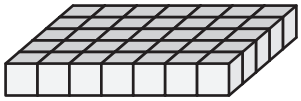

Volume = **35 yd^3**

8)

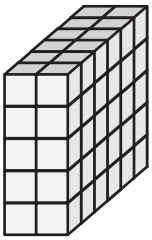

Volume = **60 yd^3**

9)

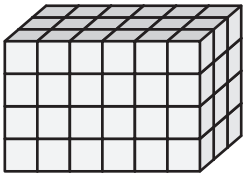

Volume = **72 yd^3**