Volume | Counting Unit Cubes

Count the unit cubes and find the volume of each solid block. = 1 in^3

1)

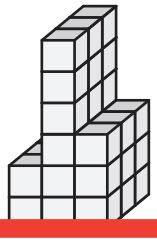

2)

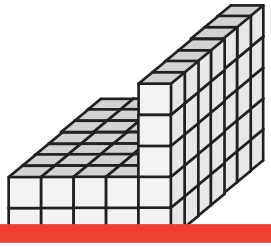

3)

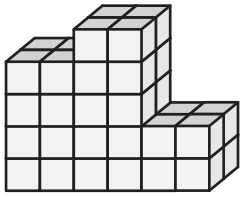

Vol

4)

Vol

Preview

Become a member to unlock unrestricted access to both printable and online worksheets.

www.tutoringhour.com

7)

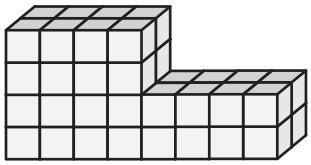

Volume = _____

8)

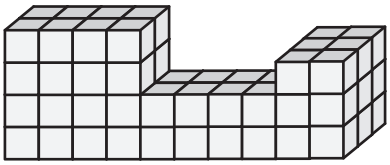

Volume = _____

9)

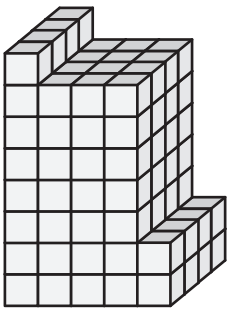

Volume = _____