Volume of a Cube

Find the volume of each cube.

1)

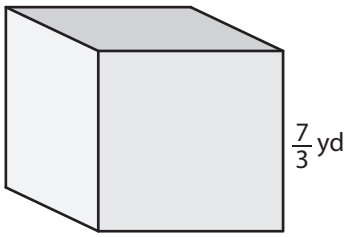

2)

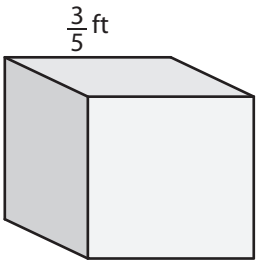

3)

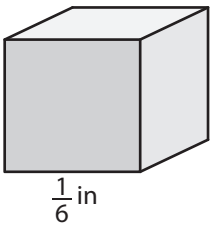

4)

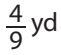

Preview

Become a member to unlock unrestricted access to both printable and online worksheets.

www.tutoringhour.com

7)

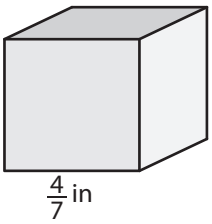

8)

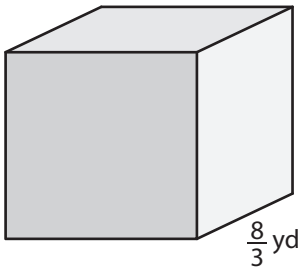

9)

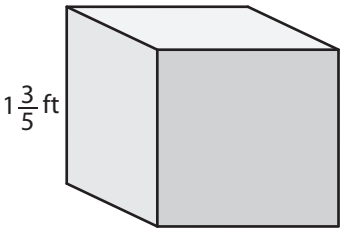