Measuring Weight | KG and G

Measure the weight of each object.

1)

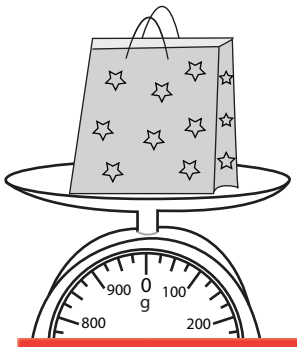

2)

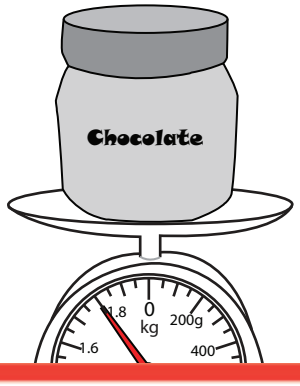

3)

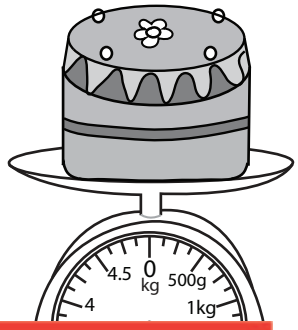

Preview

Become a member to unlock unrestricted access to both printable and online worksheets.

www.tutoringhour.com

4)

7)

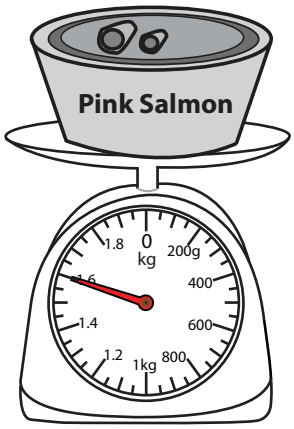

_____ kg

8)

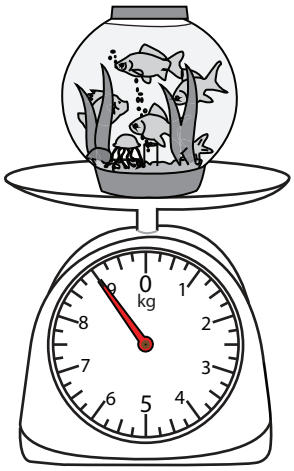

_____ kg

9)

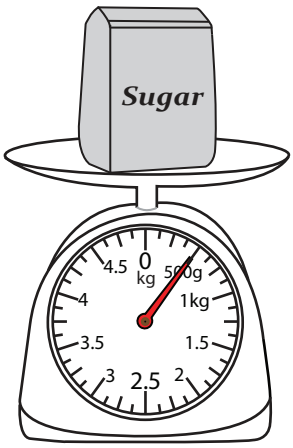

_____ g